Winter Addition

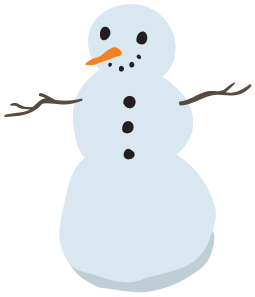

Look at the number of winter objects in the problems below and write the addition equation below it.

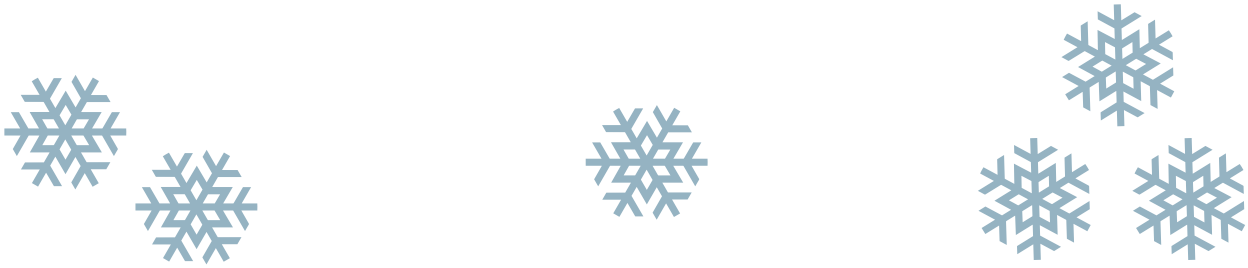

_____ + _____ = _____

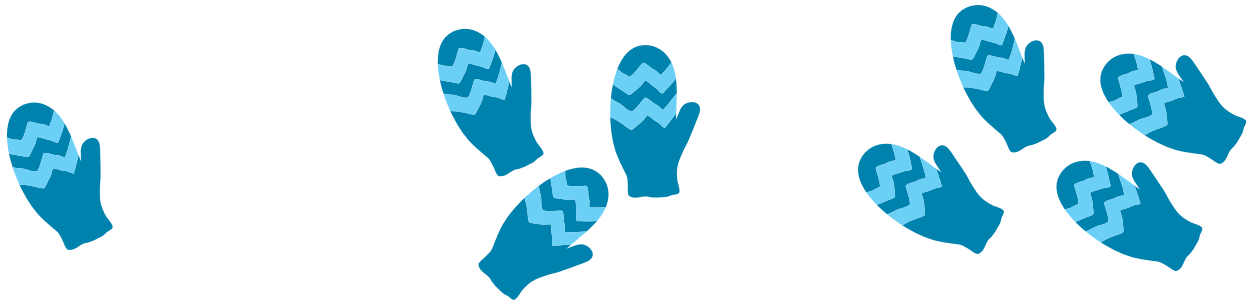

_____ + _____ = _____

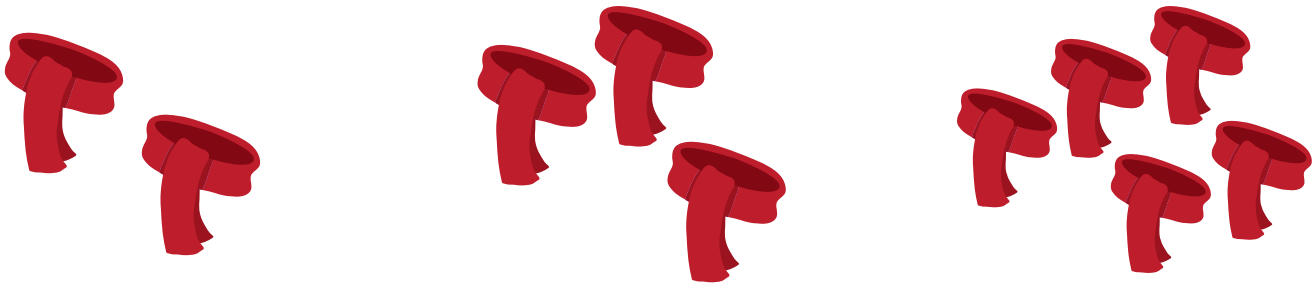

_____ + _____ = _____

© 2007 - 2019 Education.com